Sample Task Mathematics Grade 4

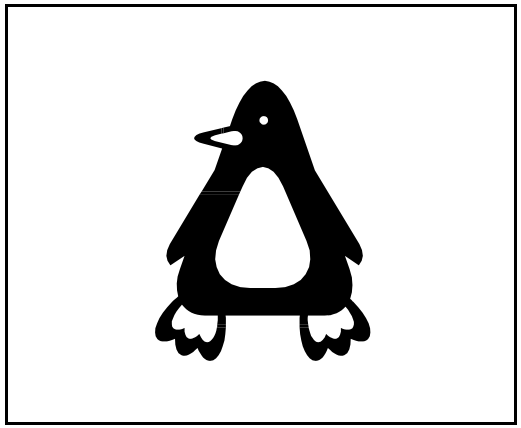

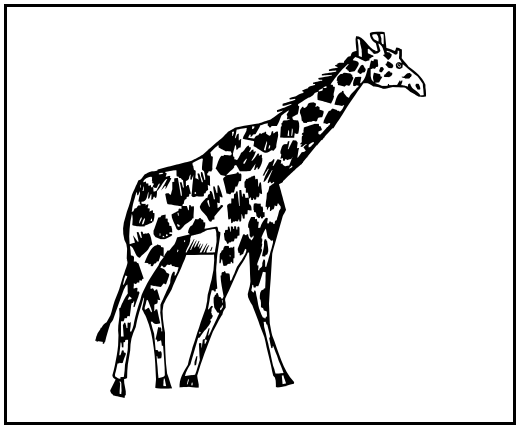

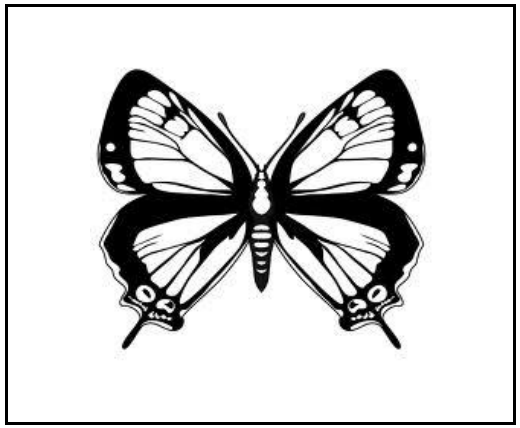

• Present the primary task to the student. Say: **Sara drew these pictures for an art project. Which of Sara's pictures has one line of symmetry?** • Point to each option and say: **this one or this one or this one** The student receives a score of 4 for a correct response. If the student does not respond, repeat the primary task *only once* exactly as it appears. If the student responds correctly after the second presentation of the primary task, the student receives a score of 4. If the student chooses an incorrect answer or does not respond, move to Level 3.	**4**
• Turn the page to provide the general prompt. • Re-present the primary task and answer options. The student receives a score of 3 for a correct response. If the student does not respond or responds incorrectly, move to Level 2.	**3**
• Indicate the correct answer and re-present the primary task and answer options. The student receives a score of 2 for a correct response. If the student does not respond or responds incorrectly, move to Level 1.	**2**
If the student does not respond or responds incorrectly at Level 2, the student receives a score of 1.	**1**

Correct answer: Student's right

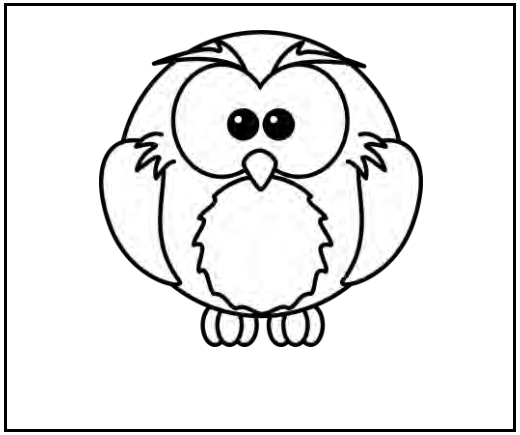

• Say: **Here is an example. Mike drew this owl. This owl has one line of symmetry.** • Turn back to the primary task page and re-present the primary task and answer options.	**3**

Illinois Alternate Assessment